+ + +
extra
moeilijk

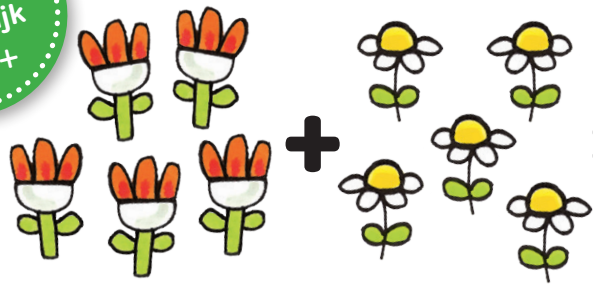

+ + +

+ = 10

10 - 10 =

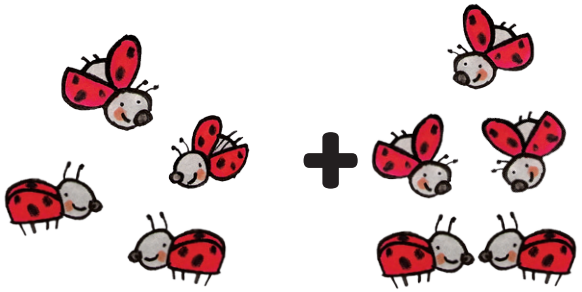

+ =

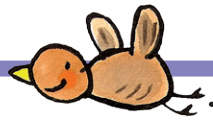

12 + 2 =

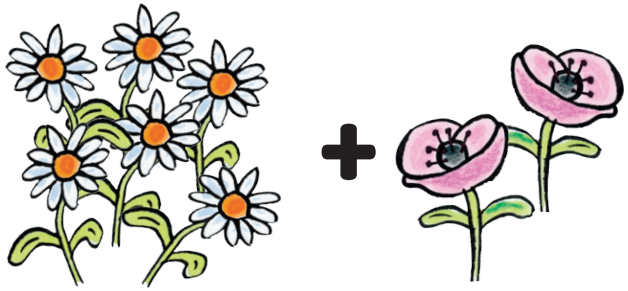

+ =

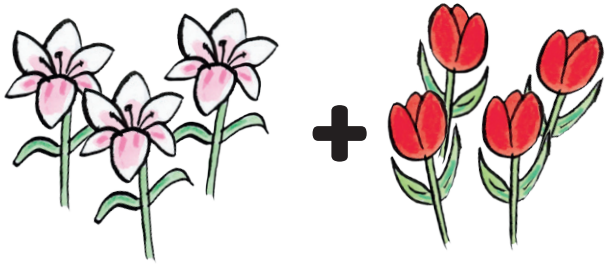

10 + 10 =

+ =

19 - 18 =